Math Review Session for Unit 1:

notes from our class discussion

Draw a polygon with 3 sides, not all sides are equal.

isoceles

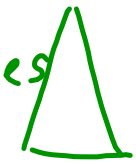

right

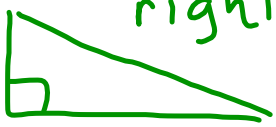

scalene

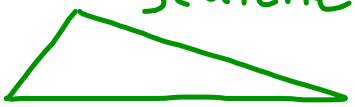

You will have similar questions about quadrangles.

Know what parallel means.

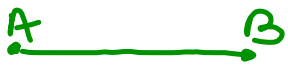

" " intersect "

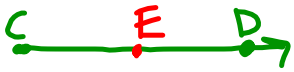

$\overline{AB}$

$\overline{BA}$

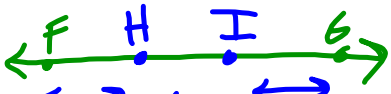

$\overrightarrow{CD}$

$\overrightarrow{CE}$

$\overleftrightarrow{HI}$ $\overleftrightarrow{FG}$ $\overleftrightarrow{HF}$

$\overleftrightarrow{FH}$ ...

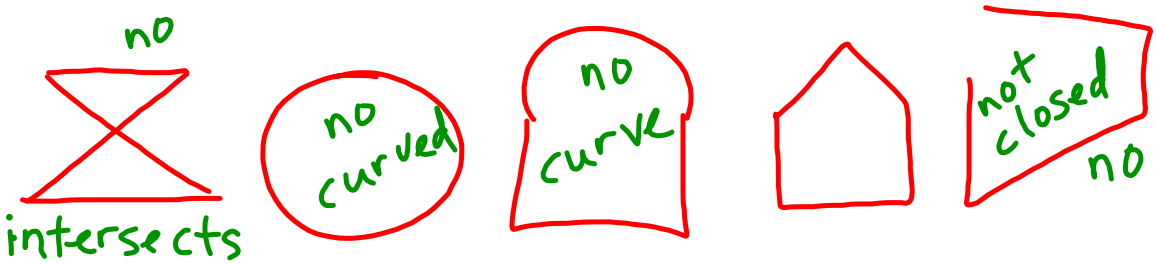

quadrangles

square
rectangle
trapezoid
kite
rhombus
parallelogram

no
intersects
no
curved
no
curve
not
closed
no

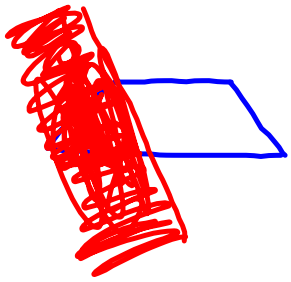

Concentric Circles

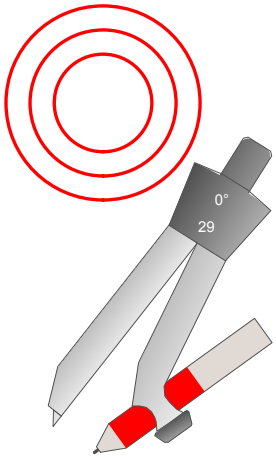

perpendicular lines

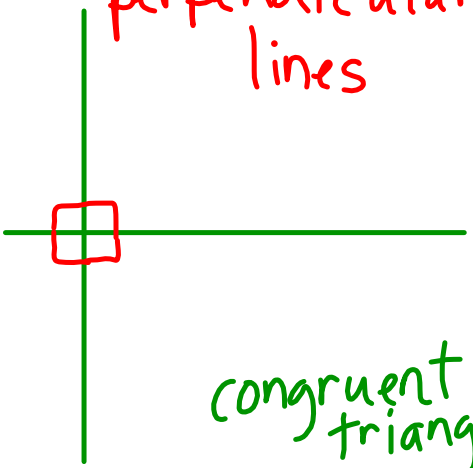

congruent triangle

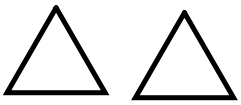

concave angle

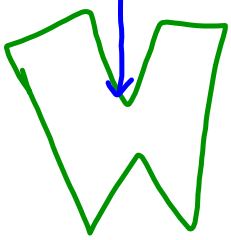

convex angle